Y6 – Spring – Block 1 – Step 5 – Scale drawing Answers

Question	Answer
1	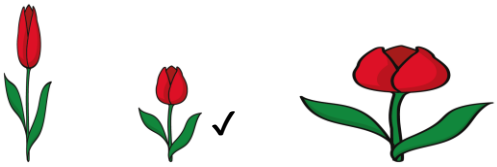 Both the height and the width have been reduced by the same factor.
2	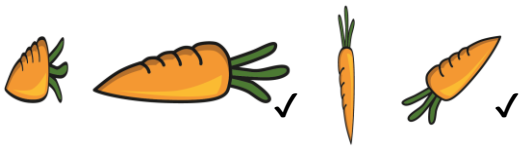 In the second picture, both the height and the width have been multiplied by the same number. In the fourth picture, the carrot has been rotated, but not changed in any other way.
3	a) 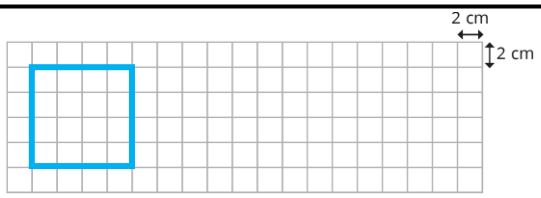 b) 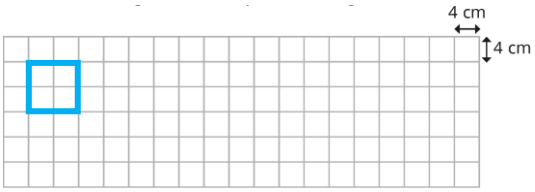 c) 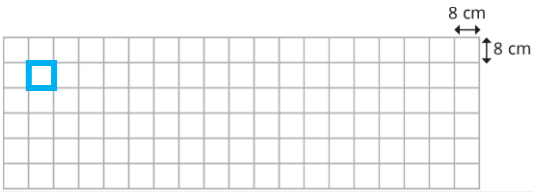
4	a) 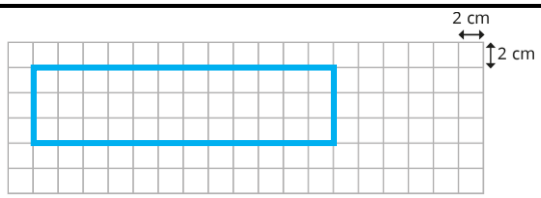 b) 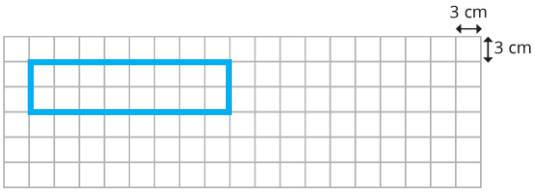
5	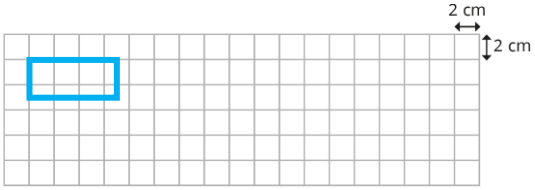

Y6 – Spring – Block 1 – Step 5 – Scale drawing Answers (continued)

Question	Answer
6	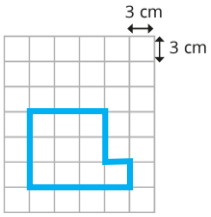
7	a) 26 squares b) 130 cm The perimeter of the actual drawing is the perimeter of the scale drawing multiplied by 5